ATMOSFÉRA

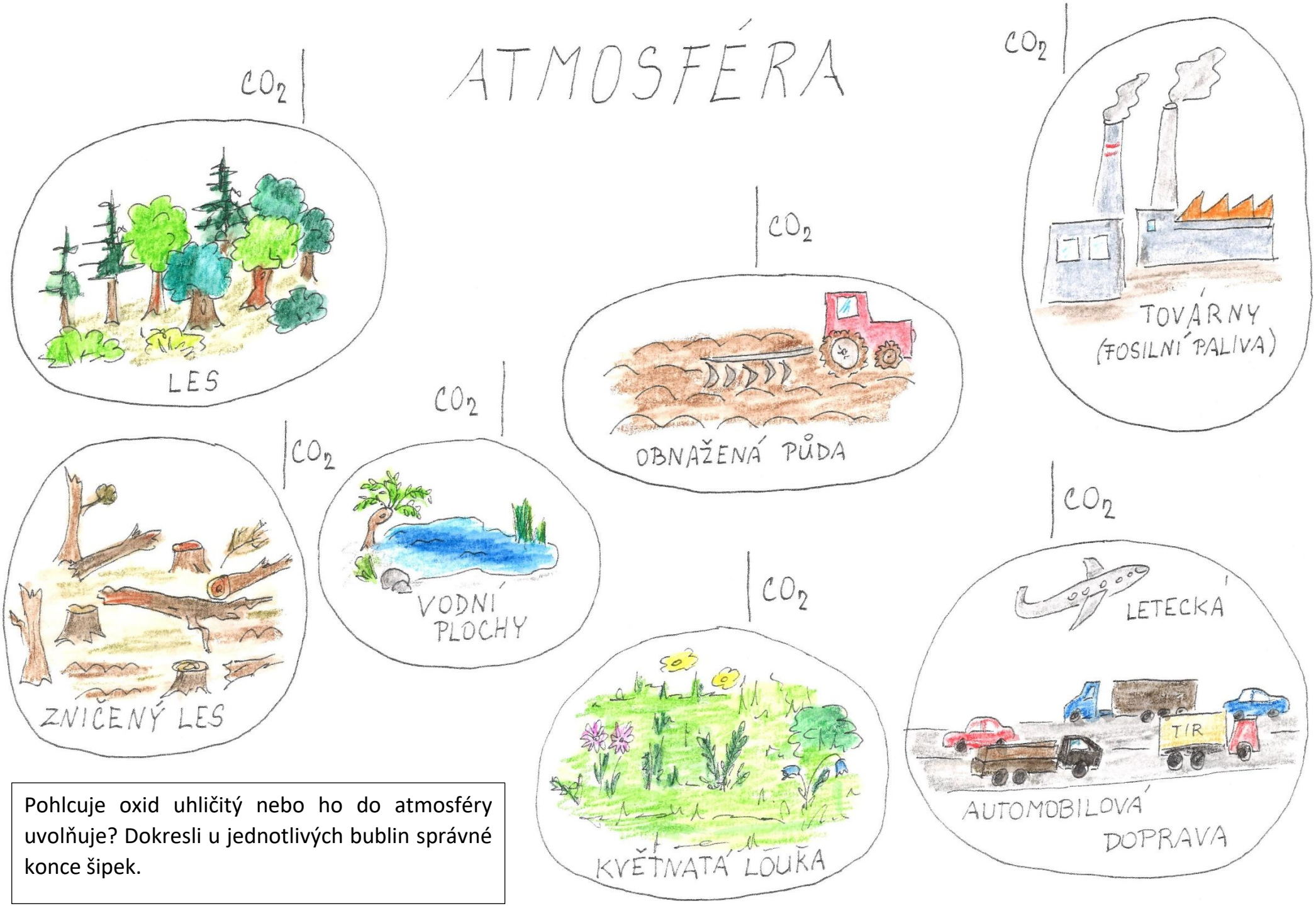

Pohlcuje oxid uhličitý nebo ho do atmosféry uvolňuje? Dokresli u jednotlivých bublin správné konce šipek.